Name: _____ Date: _____

How Many?

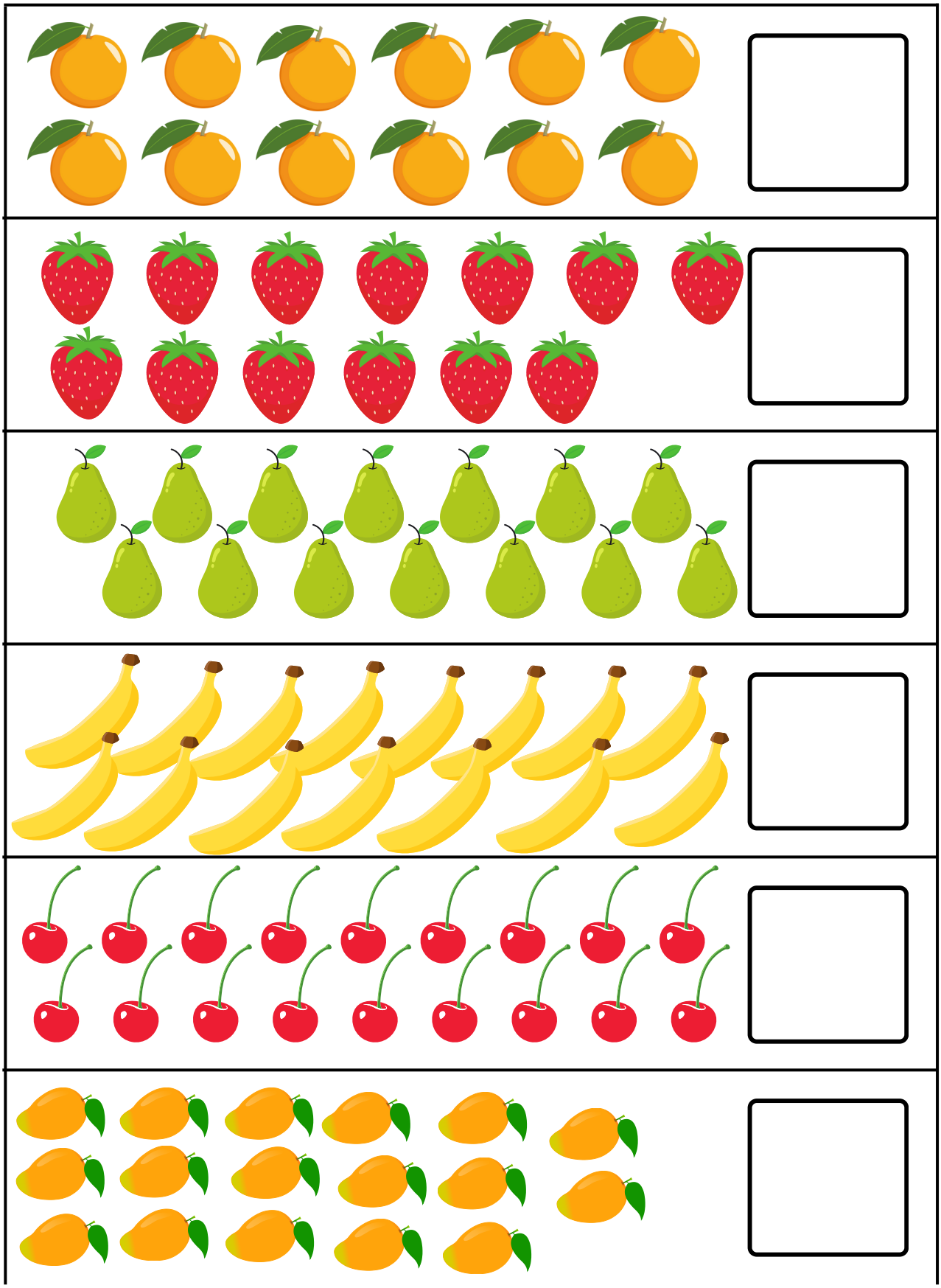

Count the objects then write the correct numeral in the boxes.

Copyright @ Littlestarsworksheets.com